NAME _____ DATE _____

COMBINATION OF THE COINS

Verify and learn whether the combination of the coins equal to the given money.

1) Anton has 20 cents in his piggy bank. Which coin or coins could be in Anton's piggy bank?

a)

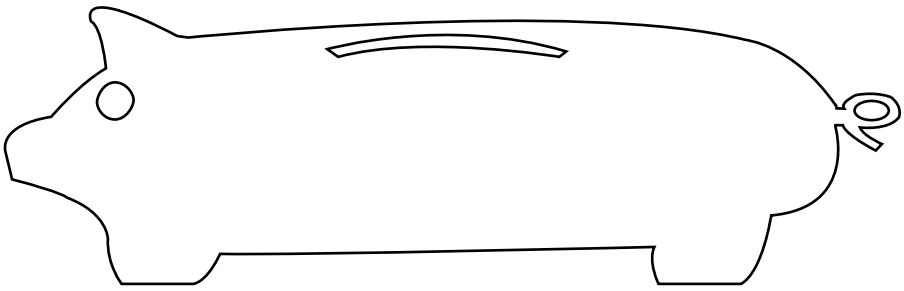

Draw to show the coins that could be in Anton's bank.

b)

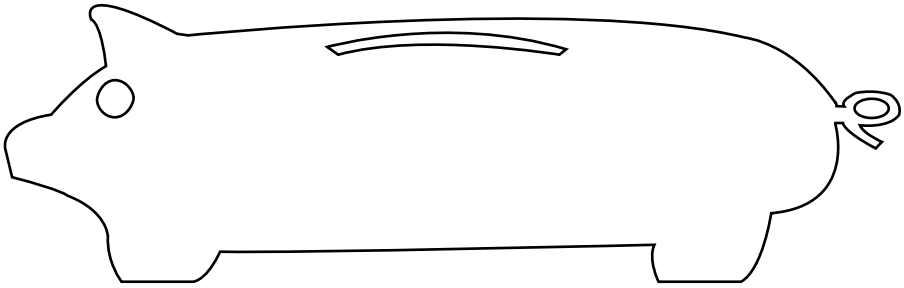

Draw a different set of coins that could be in Anton's bank.

2) Rachel has 18 cents in his piggy bank. Which coin or coins could be in Rachel's piggy bank?

a)

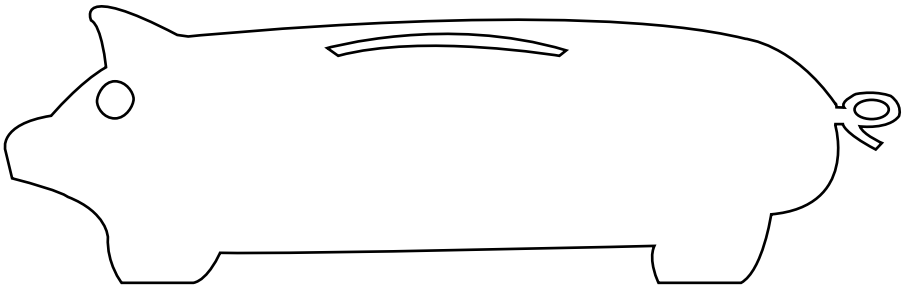

Draw to show the coins that could be in Rachel's's bank.

b)

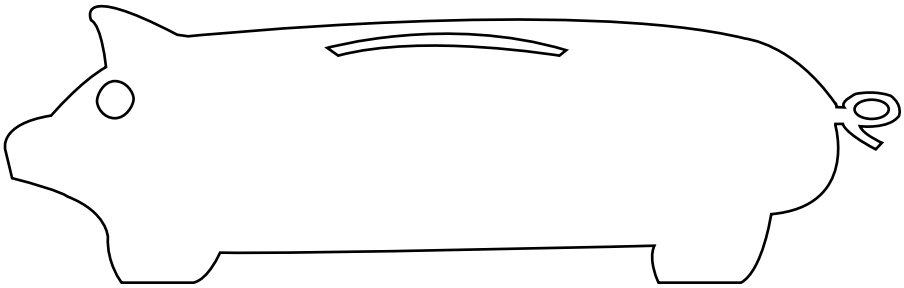

Draw a different set of coins that could be in Rachel's's bank.

edubuzzkids.com © 2013. All Rights Reserved.